Spørrekonkuranse
- Sprintnorm og kart

Navn på Gruppe:_____

Medlemmer på gruppe:_____

_____

1.

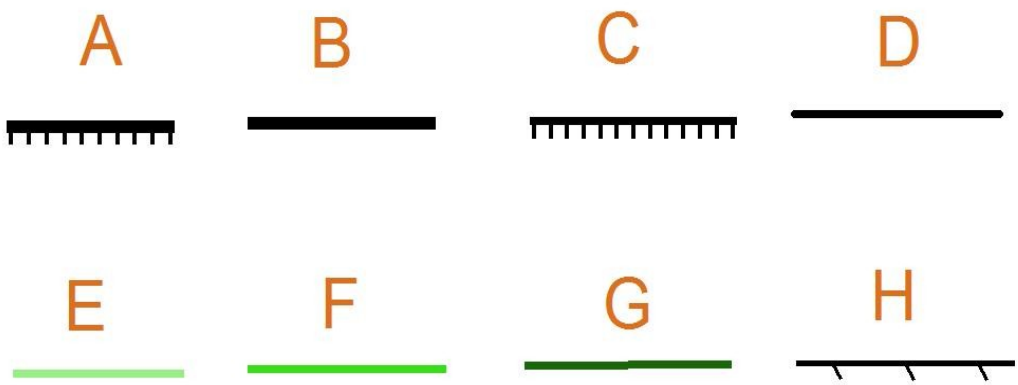

Hvilke av disse kartsymbolene har du lov til å <u>krysse</u>?

A)_____ B)_____ C)_____ D)_____

E)_____ F)_____ G)_____ H)_____

2.

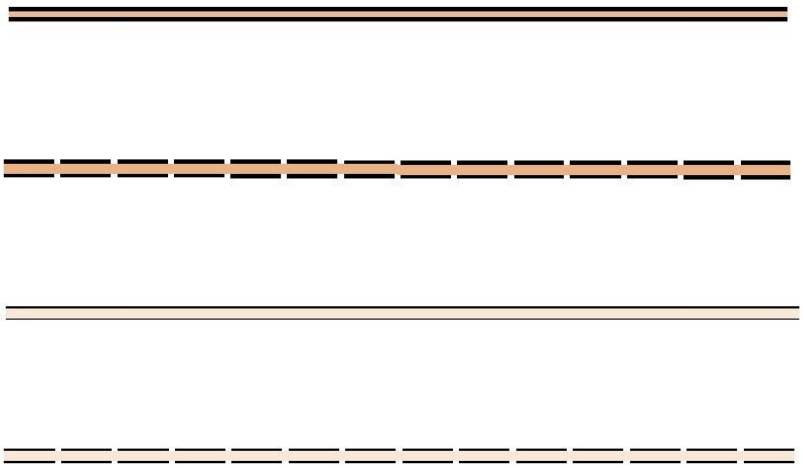

Hva betyr de forskjellige symbolene? Skriv på.

3)

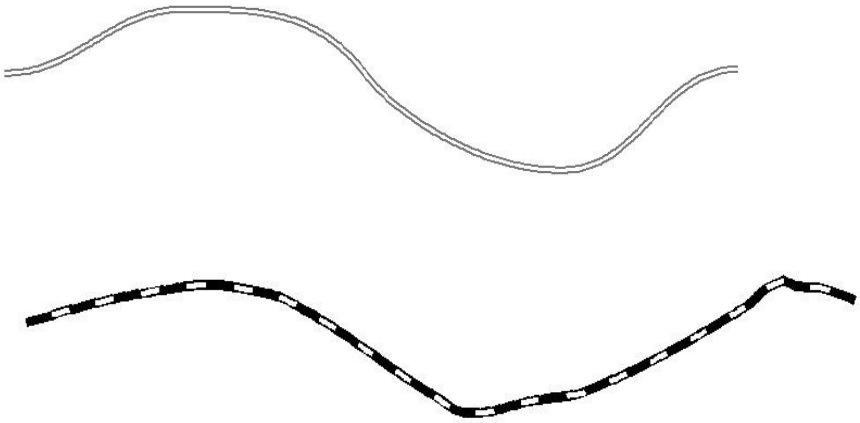

Hva betyr symbolene? Skriv på.

4)

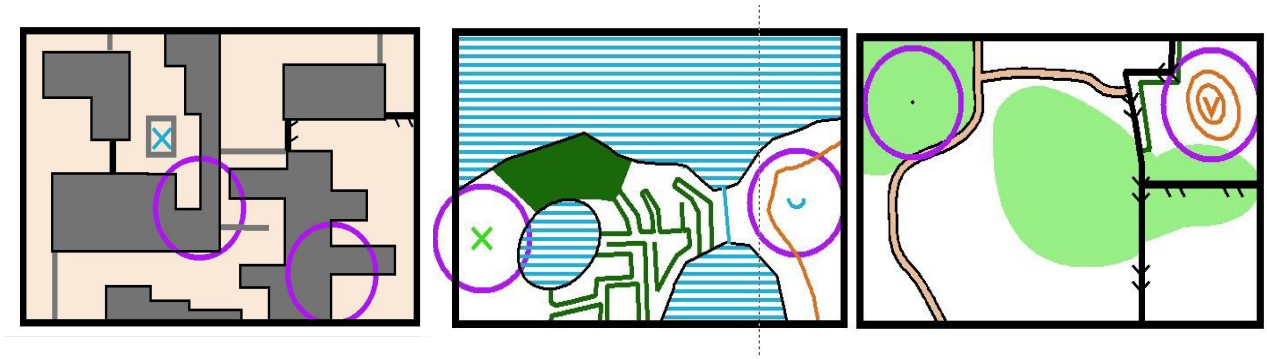

Har du lov til å løpe mellom postene uten å gå utenfor boksen?

_____ _____ _____

5)

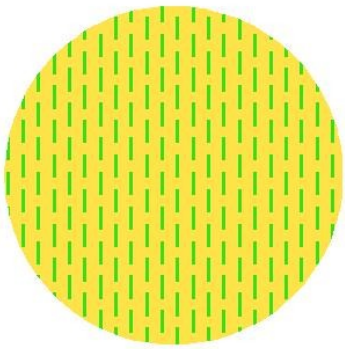

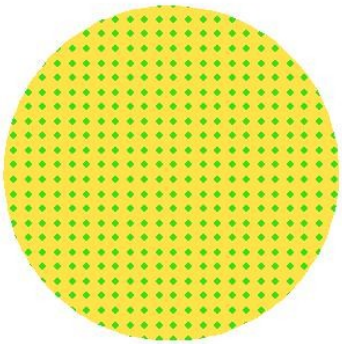

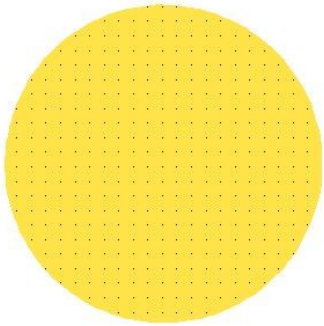

Hva betyr symbolene?

_____ _____ _____

6)

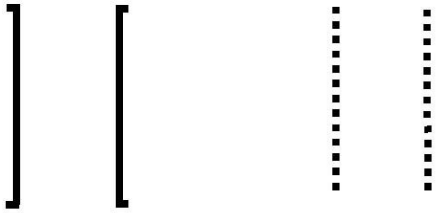

Disse symbolene kan brukes ved f.eks en vei? Hva er forskjellen på dem?

_____

_____

_____

7)

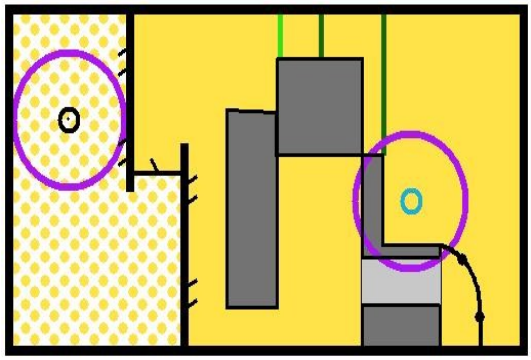

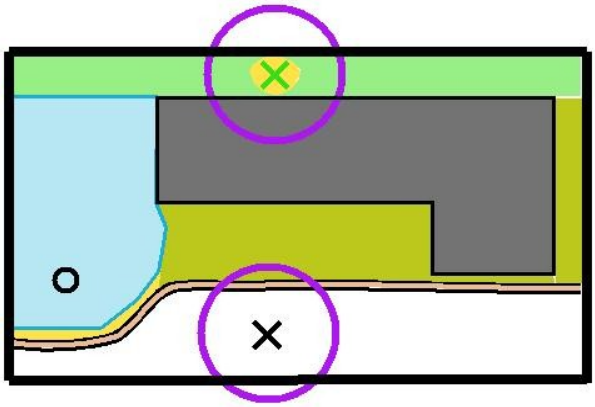

Har du lov til å løpe mellom postene uten å gå utenfor boksen?

_____ _____

8)

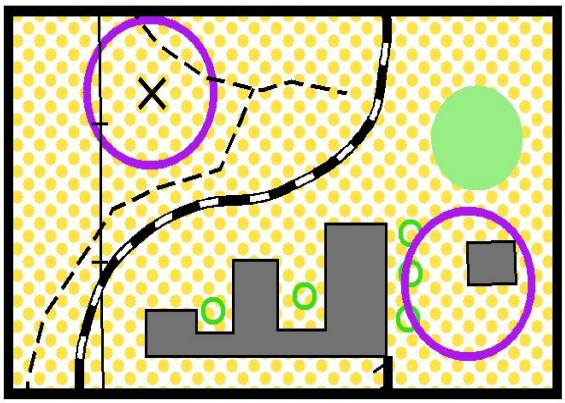

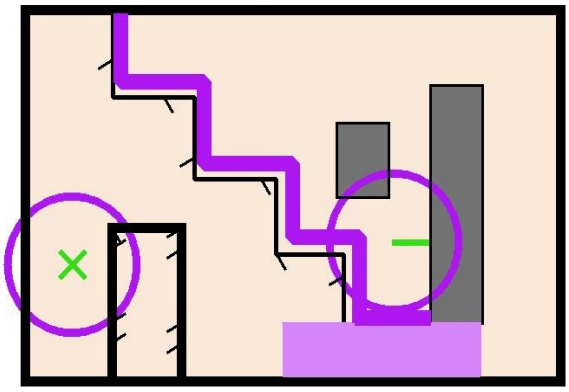

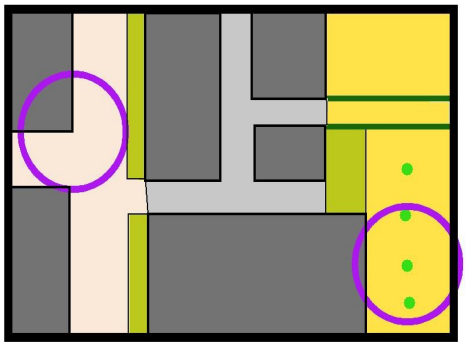

Har du lov til å løpe mellom postene uten å gå utenfor boksen?

9)

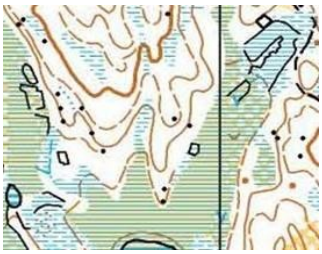

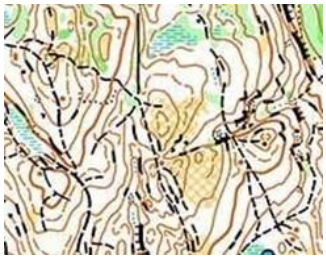

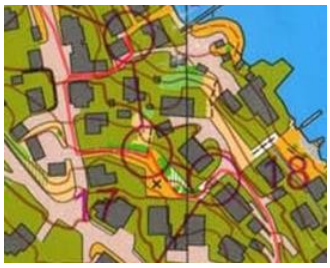

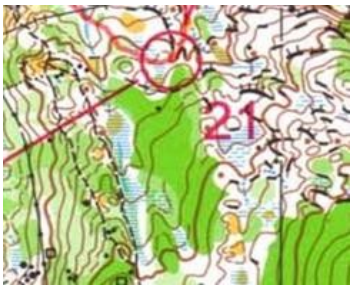

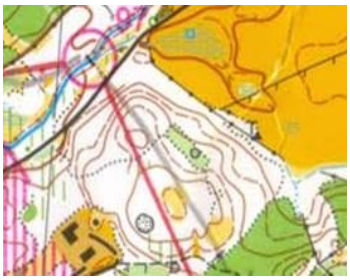

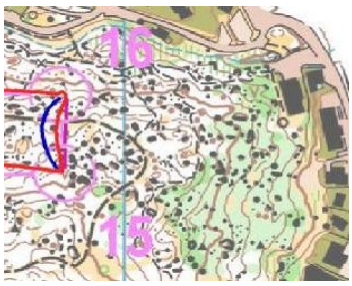

Hvilke store løp er disse kartutsnittene hentet fra?